Name: _____

Mixed Numbers and Improper Fractions

Write the mixed number and improper fraction for the shaded area of each picture.

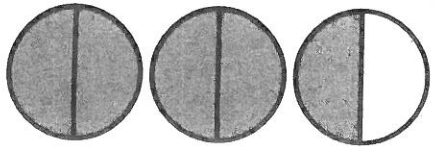	Mixed Number	Improper Fraction	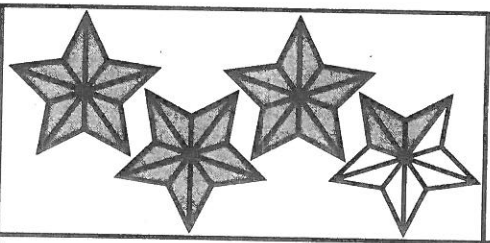	Mixed Number	Improper Fraction
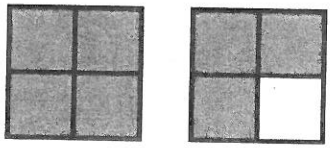	Mixed Number	Improper Fraction	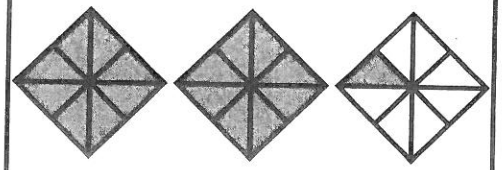	Mixed Number	Improper Fraction
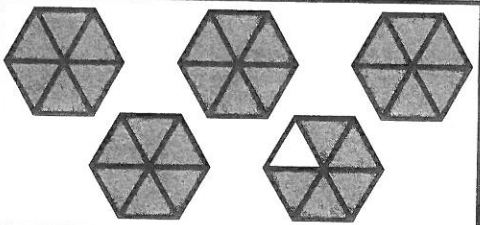	Mixed Number	Improper Fraction	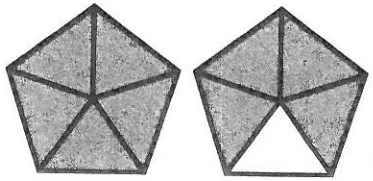	Mixed Number	Improper Fraction
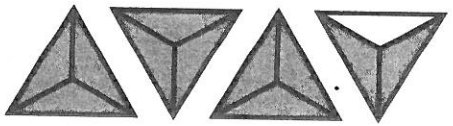	Mixed Number	Improper Fraction	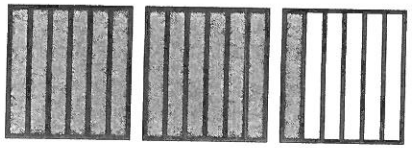	Mixed Number	Improper Fraction
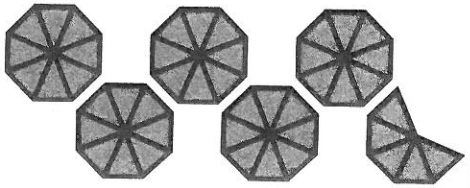	Mixed Number	Improper Fraction	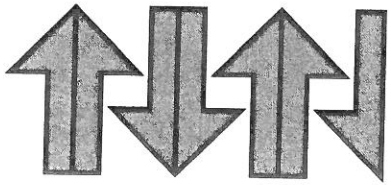	Mixed Number	Improper Fraction