Decimals

Name: _____

Colour in each grid to show the decimal. Write the equivalent fraction beside each grid.

.25

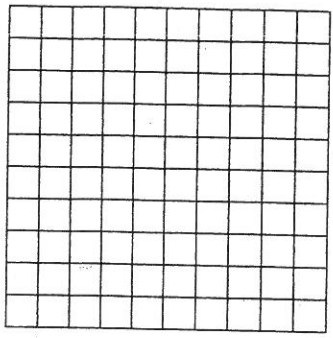

.5

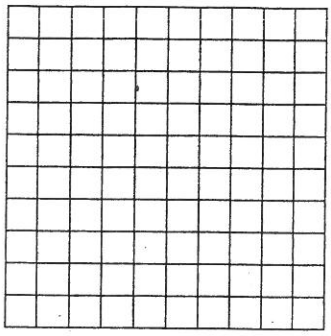

.73

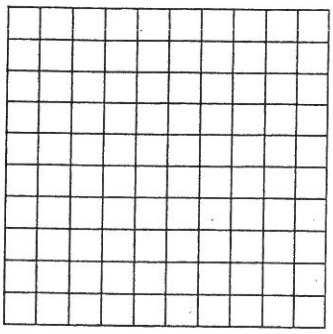

.2

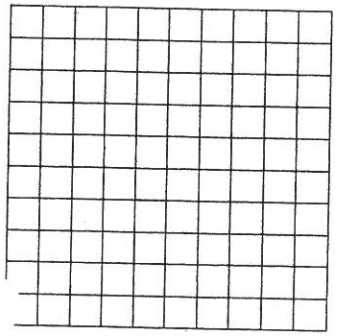

.39

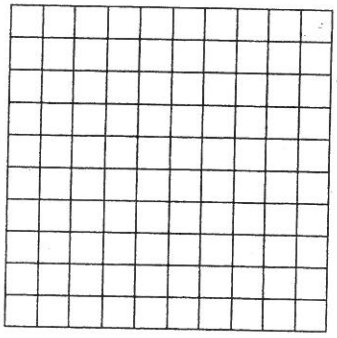

.9

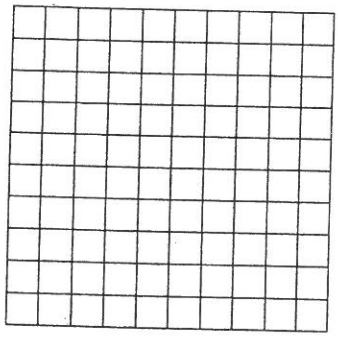

.16

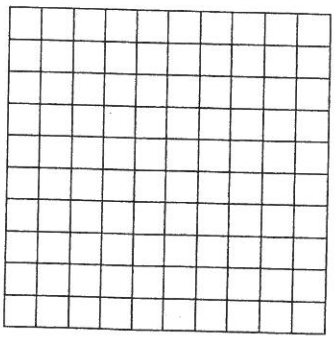

.02

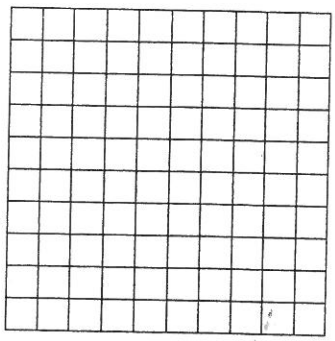

.44

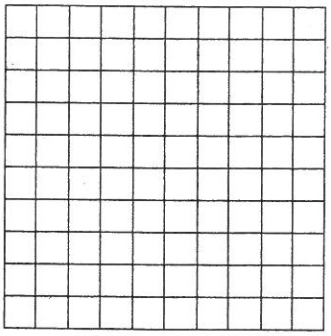

.56

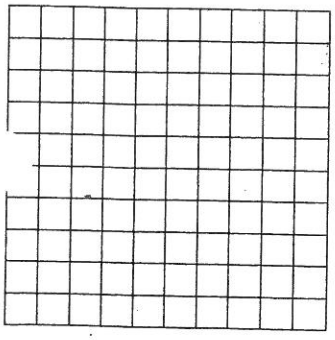

.63

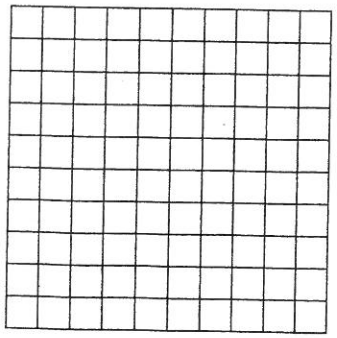

.8

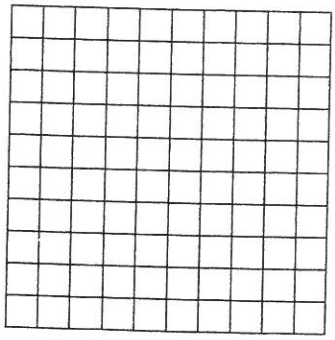